Name:

Add the coins.

1. 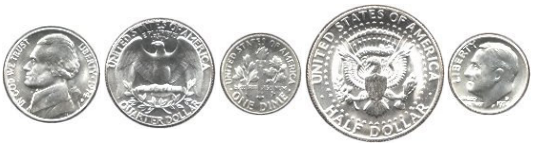 = $1.00

2. 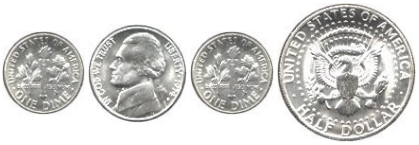 = $0.75

3. 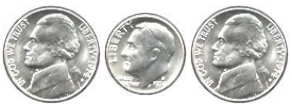 = $0.20

4. 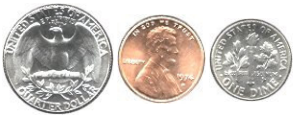 = $0.36

5. 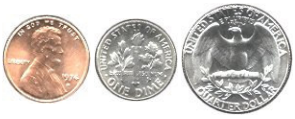 = $0.36

6. 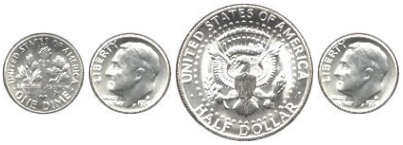 = $0.80

7. 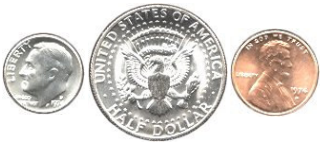 = $0.61

8. 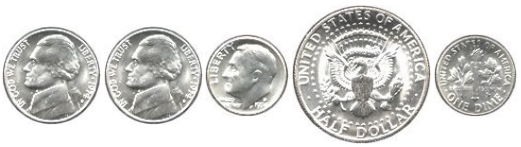 = $0.80

9. 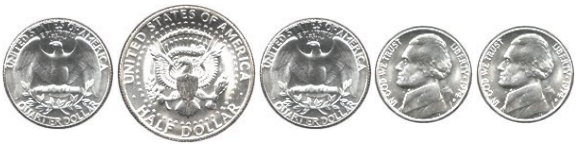 = $1.10

10. 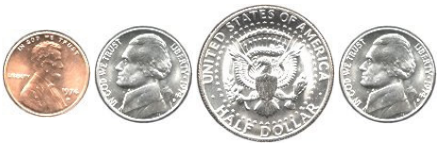 = $0.61